建築構造力学 IA・同演習 第2回 中間試験 実施日2012/06/20	学生証 番号		氏名		得点

軸力図（AFD)、せん断力図（SFD)、曲げモーメント図（BMD）を図中に描きなさい。
ただし各断面力が部材内ですべて 0 の場合は、0 を図に書きなさい。

(1)

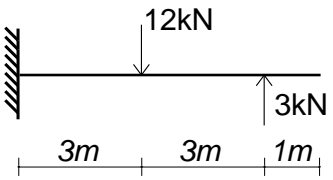

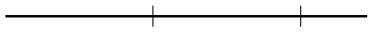

AFD

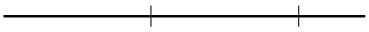

SFD

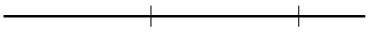

BMD

(2)

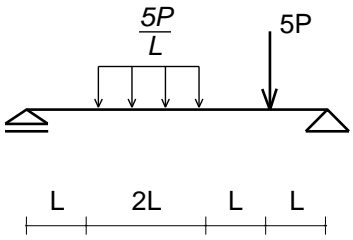

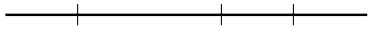

AFD

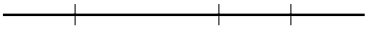

SFD

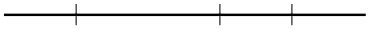

BMD

(3)

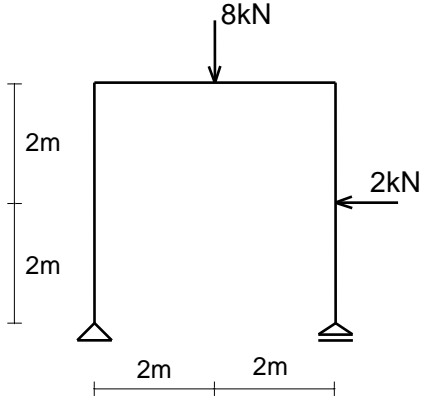

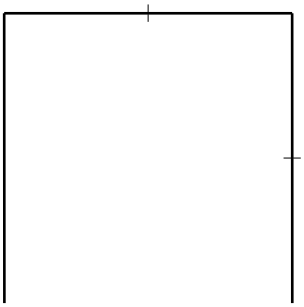

AFD

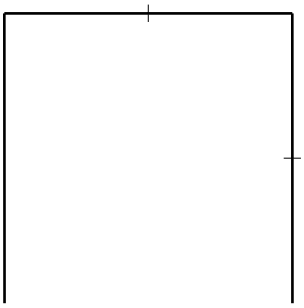

SFD

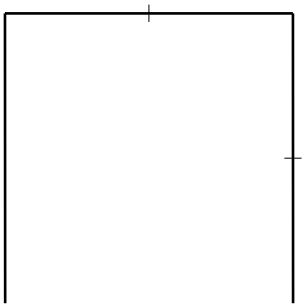

BMD

(4)

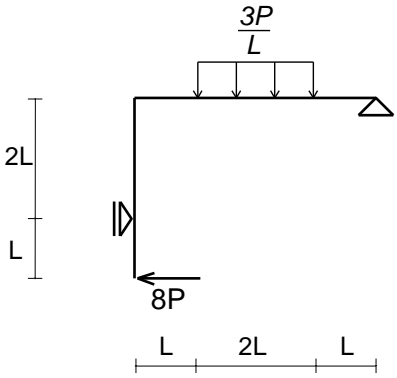

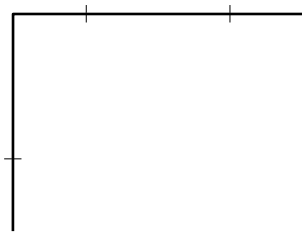

AFD

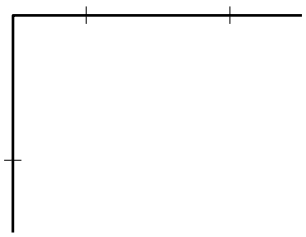

SFD

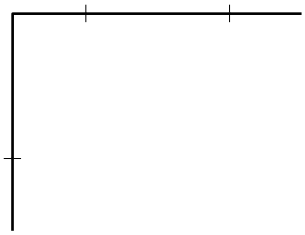

BMD